Name Date Time

LESSON 7•4

Dot Patterns with Number Models

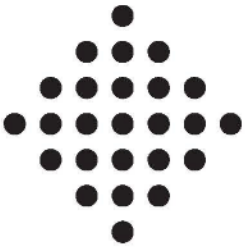

The total dots in this dot array can be found by using patterns.

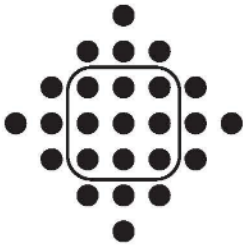

Here is one way to find the total:

$9 + (4 \times 4)$

Find as many ways as you can to use patterns to find the total dots. Show each pattern on the dot array and write a number model to describe the pattern. Use parentheses in your number model if you can.

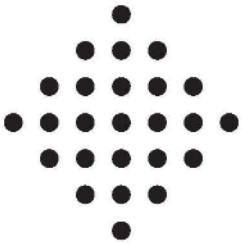

_____

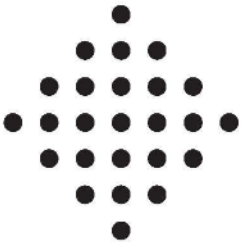

_____

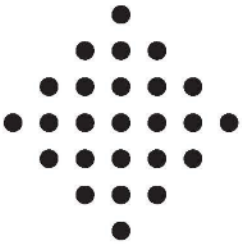

_____

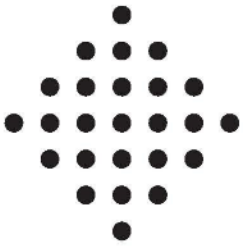

_____

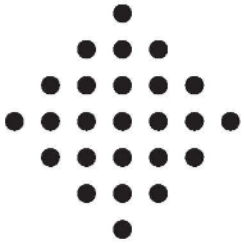

_____

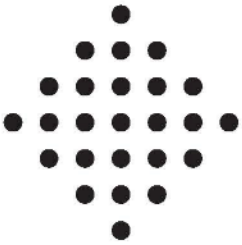

_____

Copyright © Wright Group/McGraw-Hill